MINNESOTA
MUSIC TEACHERS ASSOCIATION

# Theory - Written Exam

**Level 3**

**Student Name:** _____ **Student #:** _____ **Teacher #:** _____ **Written Score** _____**/33**

***I promise that on this test I have answered each question myself, without help from my family, another student, teacher, or by looking up answers on the web or in a book.***

**Student's Signature:** _____

**1.**

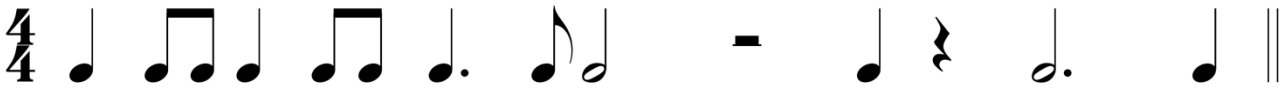

**Rhythm _____/3**

Add bar lines to the rhythm below.

**2.**

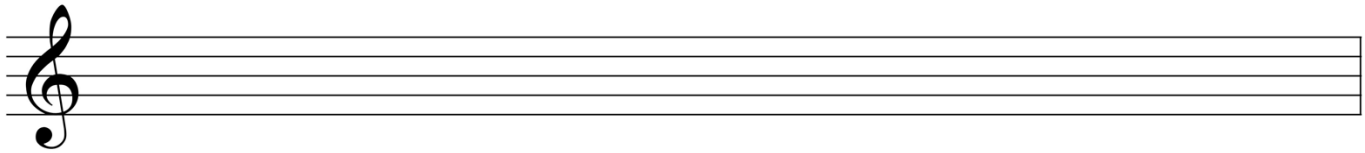

**Scale _____/3**

On the staff below:

- Write the **D major** key signature at the start of the staff.
- Write the **D major** scale in whole notes ascending. Use accidentals **ONLY IF NECESSARY**.

**3.**

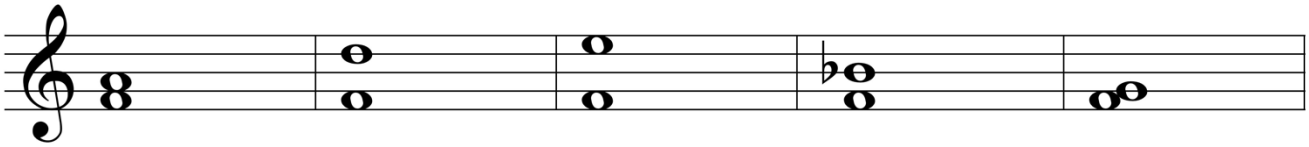

**Intervals _____/5**

Identify each interval below by size (e.g., 2nd).

_____ _____ _____ _____ _____

**4.**

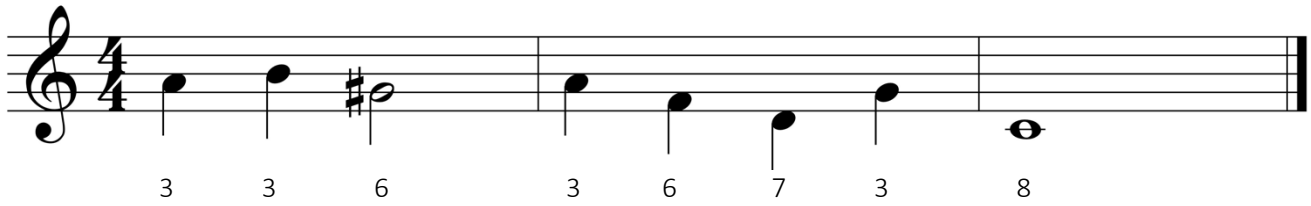

**Two-Part Counterpoint _____/4**

In the excerpt below, the lower voice and figures are given. Write the upper voice above each given note.

**5.**

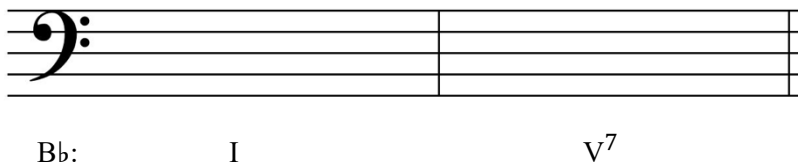

**Chords _____/5**

- Write the **B♭ major** key signature at the start of the staff.
- Write the tonic triad and dominant-seventh chord in root position using whole notes. Use accidentals only if necessary.

**6.**

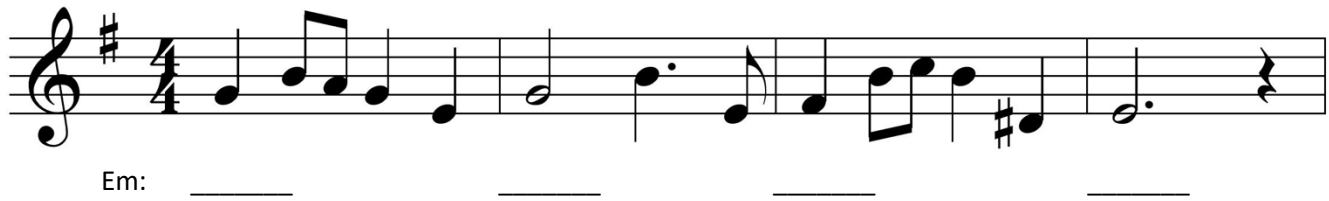

**Melodic Harmonization _____/4**

Harmonize each measure with either I (i) or V.

**7.**

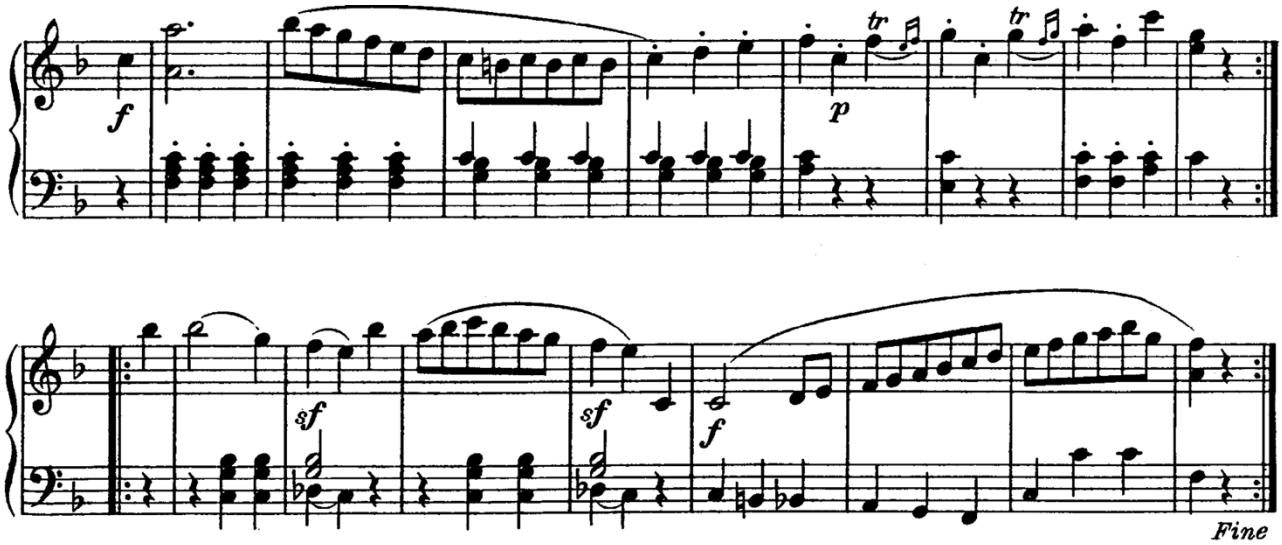

**Analysis _____/9**

Ludwig van Beethoven, *German Dance WoO 8 No. 3*.

1. In what key is this piece written? _____

2. What is the best time signature for this piece? _____

3. The form of this piece is Binary (AB). Give measure numbers for each section.

A = _____ B = _____

4. Provide a harmonic (Roman numeral) analysis for each blank (four blanks total).

5. What kind of cadence is in measures 15-16 (circle)? Half Full (authentic)

____ _____ _____ ____

**Student Name:** _____ **Student #:** _____ **Teacher #:** _____ **Aural Score** _____/22

**8. Scale Identification _____/1**

Listen to a scale played twice. Circle if it is major, natural minor or harmonic minor.

major natural minor harmonic minor

**9. Interval Identification _____/4**

Listen to a major scale. Then listen to four intervals played melodically and harmonically. Each interval will be played three times. Circle the interval you hear.

Interval 1: 2nd 3rd 4th 5th 6th 7th 8th

Interval 2: 2nd 3rd 4th 5th 6th 7th 8th

Interval 3: 2nd 3rd 4th 5th 6th 7th 8th

Interval 4: 2nd 3rd 4th 5th 6th 7th 8th

**10. Harmonic Dictation _____/4**

Listen to a chord progression played three times. Identify each chord by Roman numeral, I (i) or V7.

_____ _____ _____ _____

**11.**

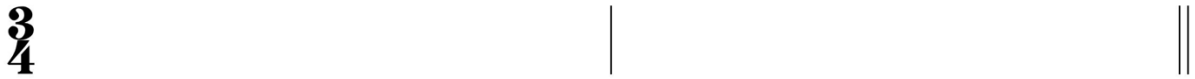

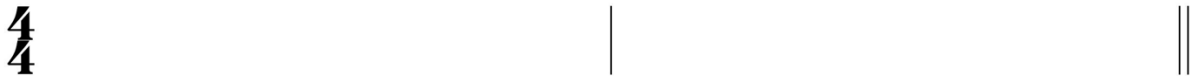

**Rhythmic Dictation _____/4**

Listen to two rhythms played three times each. Write the rhythm you hear.

**12. Form and Harmony Identification _____/5**

Listen to a short piece that has three or four phrases played three times.

- Determine how many phrases you hear.
- Identify if each phrase ends on the tonic (I or i) or dominant (V7) harmony.
- Note: Four lines are given. However, if the piece only has three phrases, ignore the last line.
- Identify the order of the phrases using *A* and *B*. (Do not use *C.*)

Number of phrases: _____

Phrase 1 ends on (circle): tonic dominant

Phrase 2 ends on (circle): tonic dominant

Phrase 3 ends on (circle): tonic dominant

Phrase 4 ends on (circle): tonic dominant

Form (order of phrases): _____

**13.**

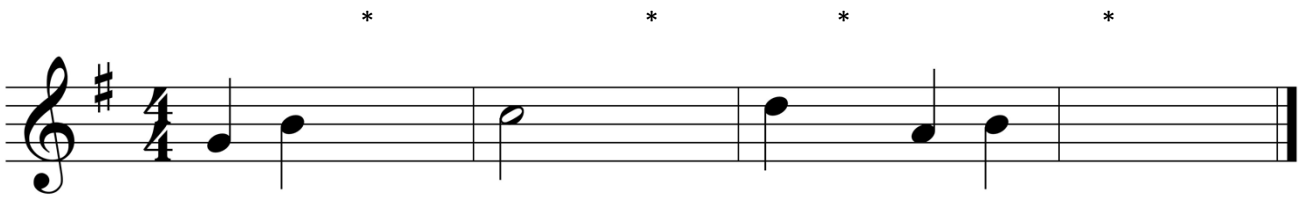

**Melodic Dictation _____/4**

Listen to a short melody played four times. Fill in the missing pitch and its rhythm above each *. There will be one note per *.

**1. Scales and Cadences**

Play the following scales with either hand, one octave, ascending and descending. End with scale with a full (authentic) cadence.

- F major
- B natural minor

**2. Chords**

Play the following three-note chords in root position.

- I in B♭ major
- V in B♭ major
- i in D minor
- V# in D minor

**3.**

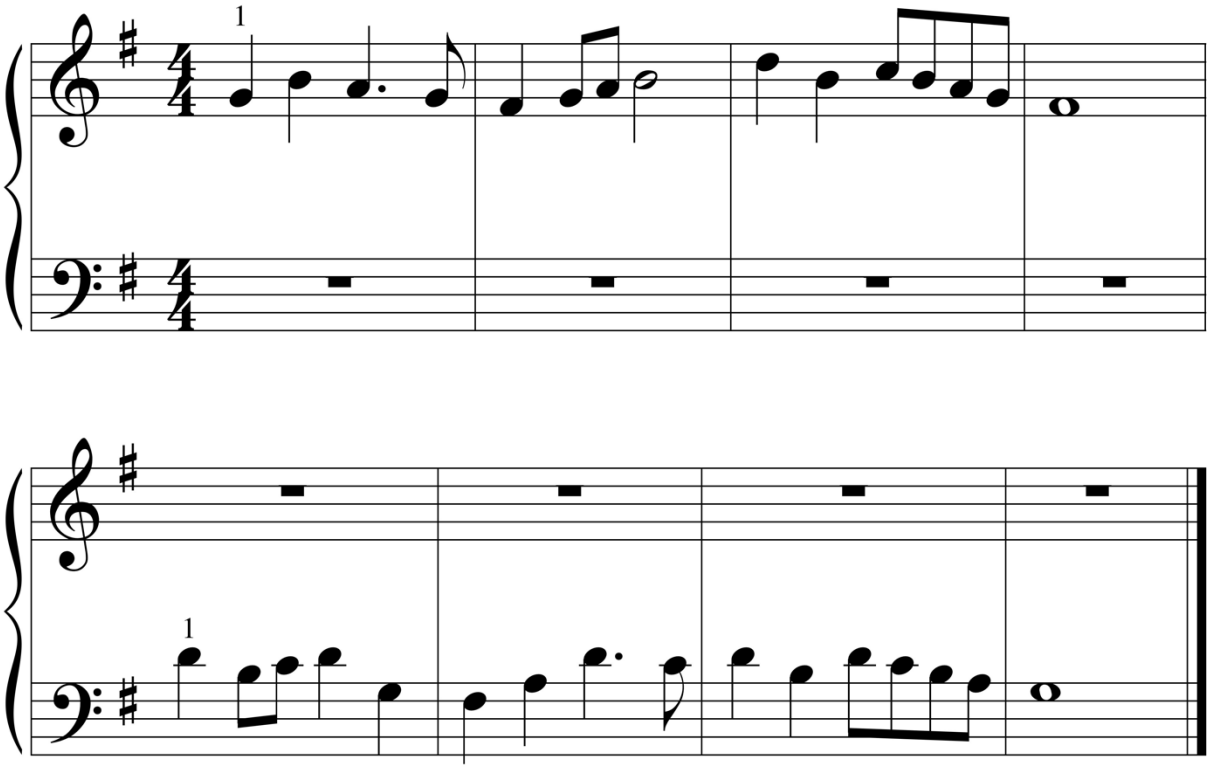

**Sight Reading and Transposing**

a. Clap or tap the rhythm of the example below.
b. Identify the intervals by direction and size.
c. In what key is this piece written?
d. Play the scale for no points.
e. Play the piece.
f. Play the **D major** scale for no points.
g. Transpose the piece to **D major.**

**4.**

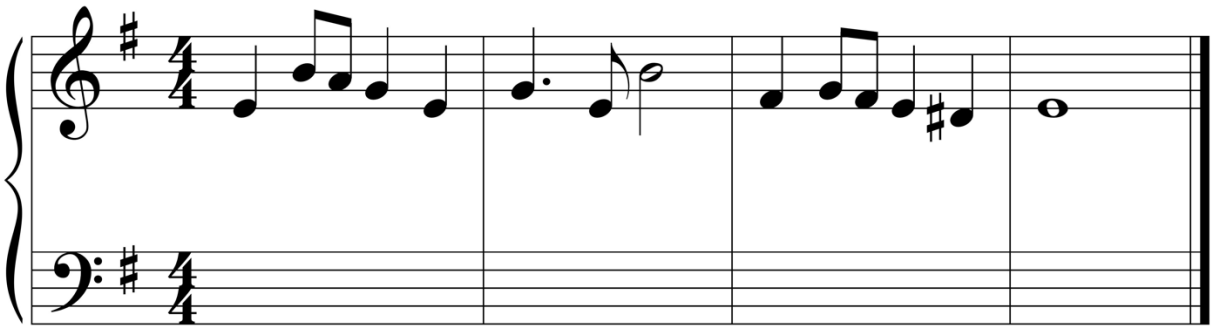

**Melody and Harmony**

a. This piece is in **E minor.** Play the **E minor** scale for no points.
b. With the right hand, play the melody alone.
c. With the left hand, play the chords alone.
d. Play both hands together.

Em: i i V♯ i

**5. Play Back**

Listen to two measures of a melody in F major played three times. Play back the melody.